Name : _____

Place Value Pumpkin

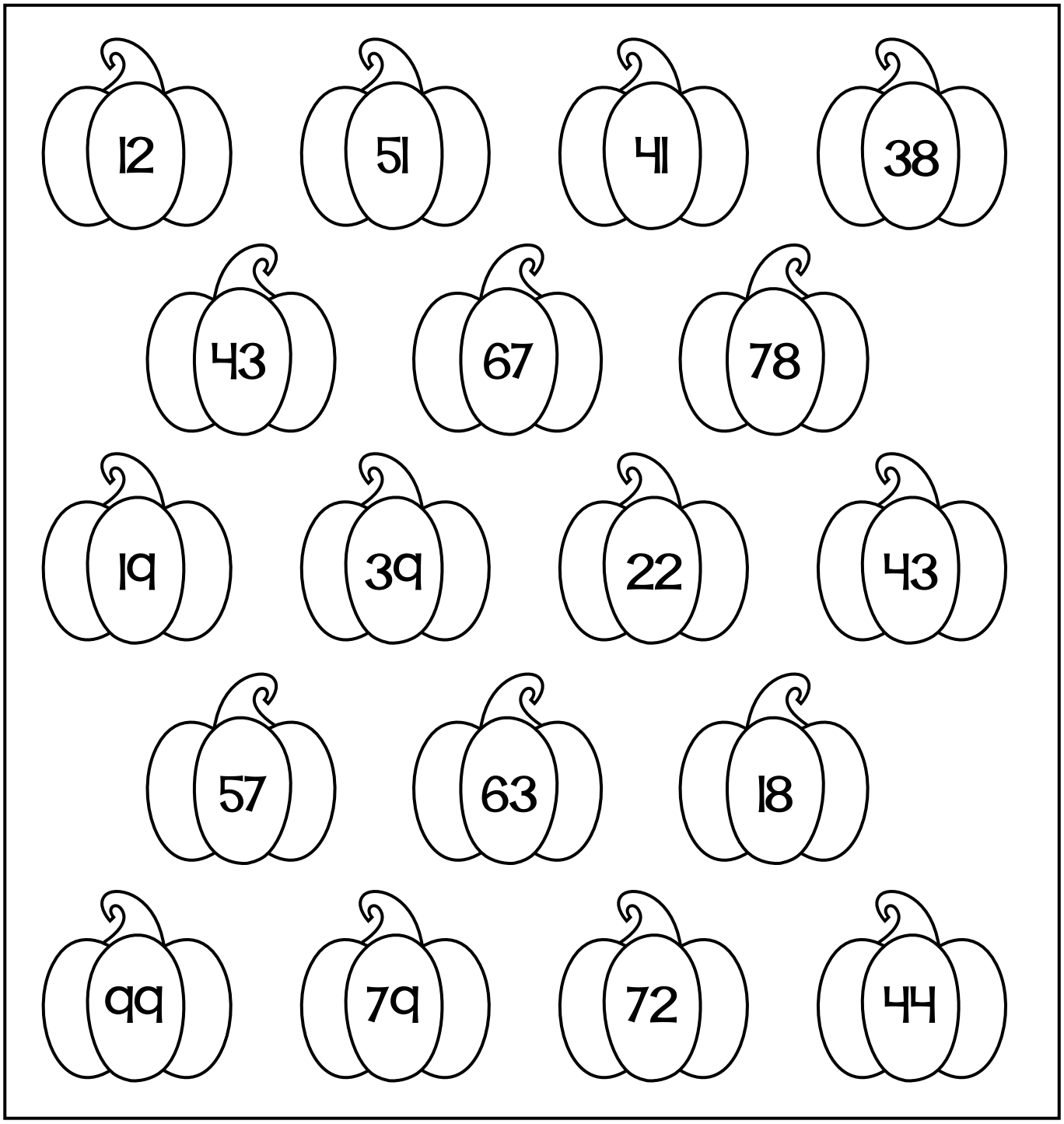

Directions: Color the pumpkin according to the code.

orange 2 ones place | yellow 5 tens place | blue 8 ones place

red 4 tens place | green 6 tens place | brown 9 ones place

Name : _____

Place Value Candy Corn

Directions: Fill in the correct tens and ones place for the given number.

Number	Tens and Ones	Number	Tens and Ones
58	_____ tens _____ ones	12	_____ tens _____ ones
18	_____ tens _____ ones	95	_____ tens _____ ones
62	_____ tens _____ ones	67	_____ _____ ones
97	_____ tens _____ ones	74	_____ tens _____ ones
33	_____ tens _____ ones	66	_____ tens _____ ones
26	_____ tens _____ ones	85	_____ tens _____ ones

Name : _____

Hundreds, Tens and Ones

Directions: Fill in the correct hundreds, tens and ones place for the given number.

475 →

H	T	O

281 →

H	T	O

326 →

H	T	O

527 →

H	T	O

702 →

H	T	O

Name : _____

Hundreds, Tens and Ones

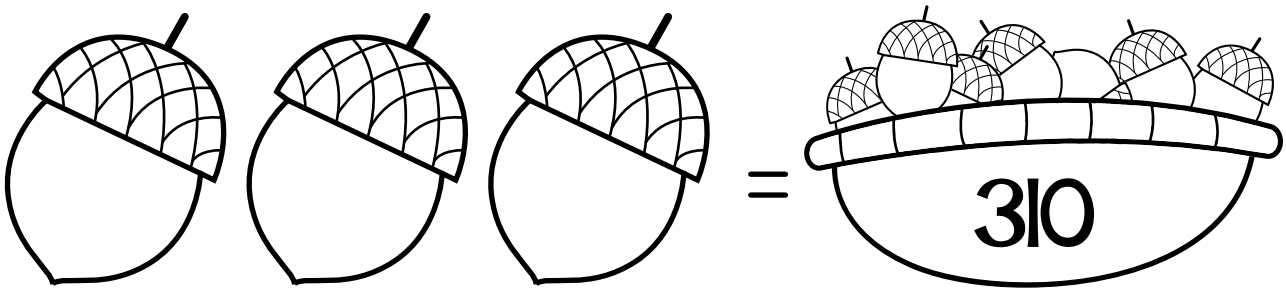

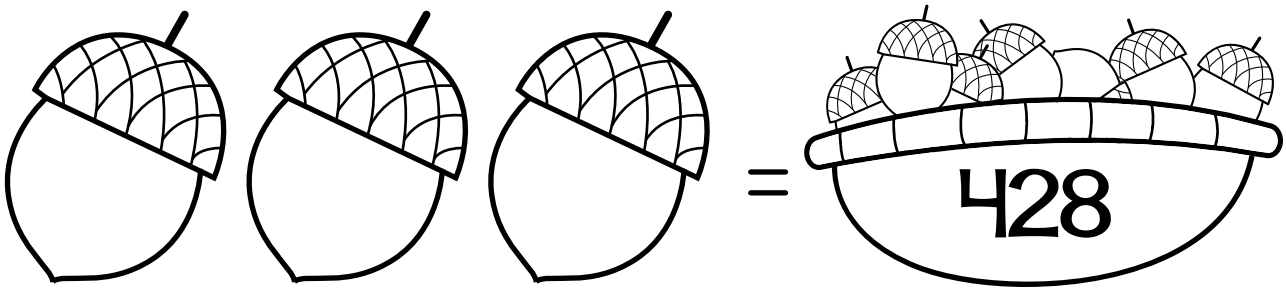

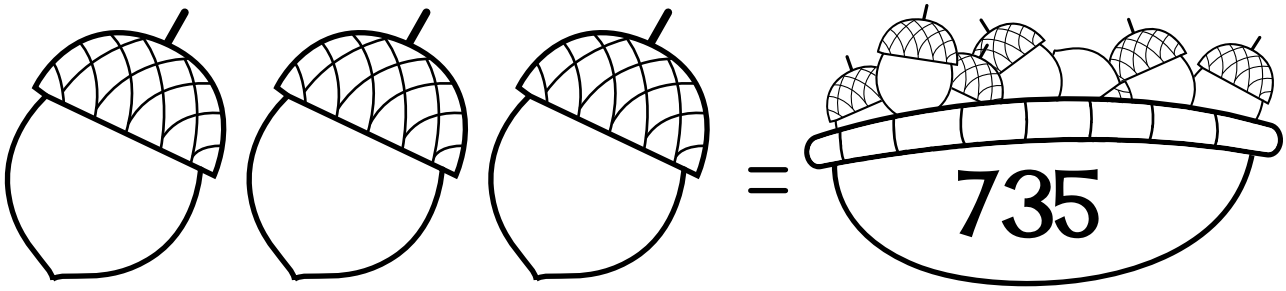

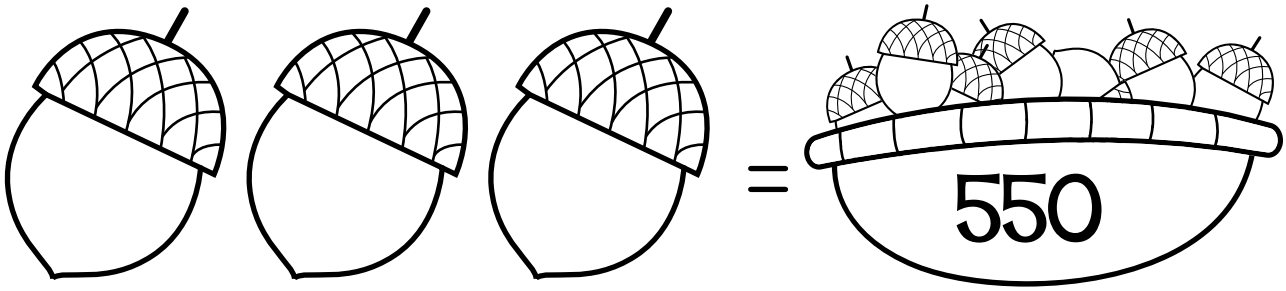

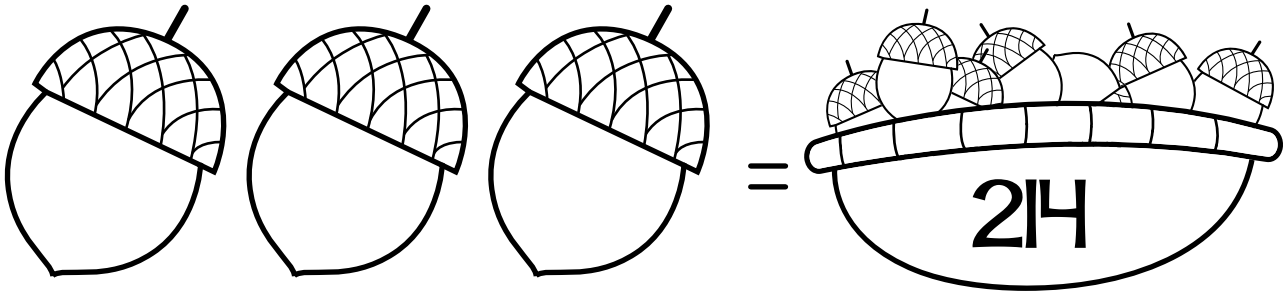

Directions: Fill in the correct hundreds, tens and ones place for the given number.

Name : _____

Tens and Ones

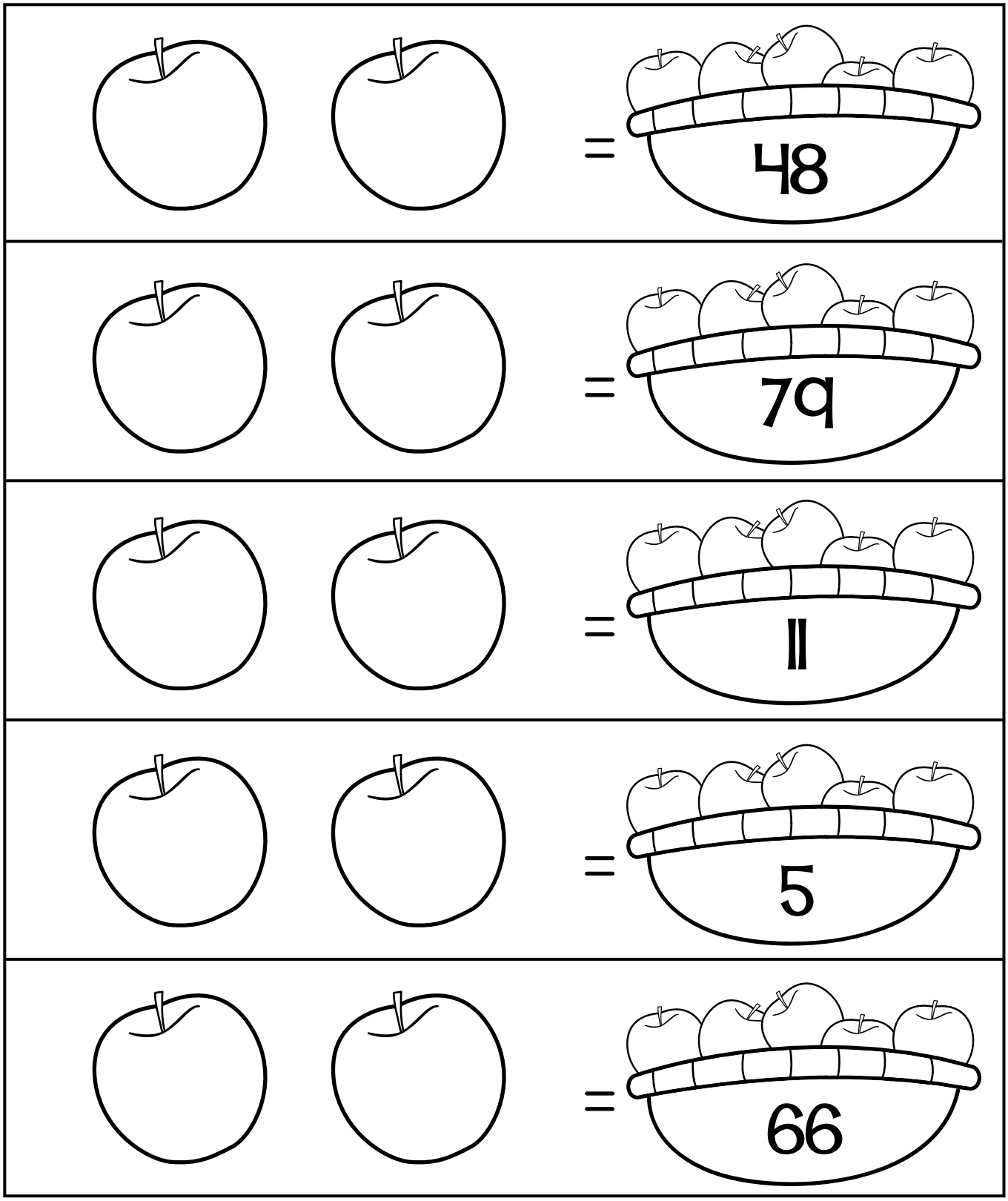

Directions: Fill in the correct tens and ones place for the given number.

Name : _____

Tens and Ones

Directions: Count the blocks and fill in the boxes with the correct answer.

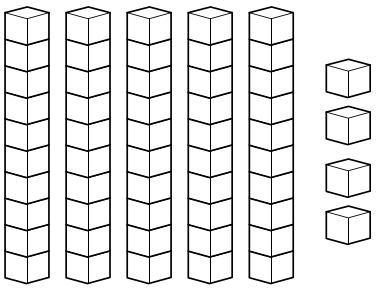

Tens	Ones	In all

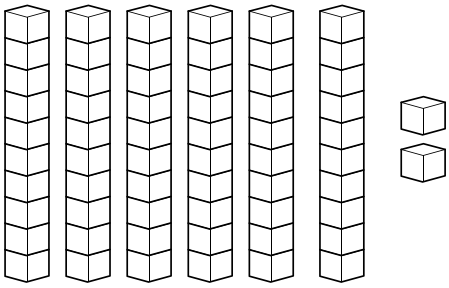

Tens	Ones	In all

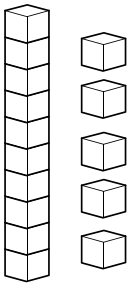

Tens	Ones	In all

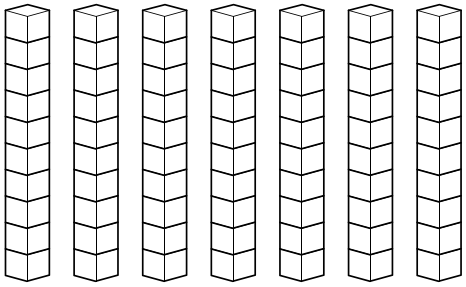

Tens	Ones	In all

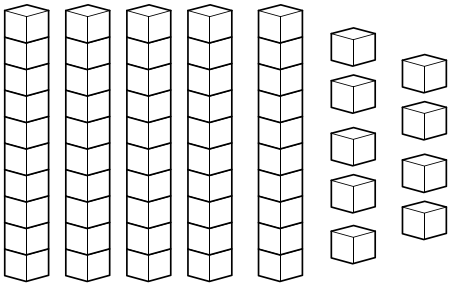

Tens	Ones	In all

Name : _____

Draw and Expand

Directions: Draw the numbers by tens and ones using blocks. Write the expanded form for the last column.

Number	Draw	Expand
28		☐ + ☐ = ☐
40		☐ + ☐ = ☐
44		☐ + ☐ = ☐
53		☐ + ☐ = ☐
35		☐ + ☐ = ☐

Name : _____

Draw and Expand

Directions: Draw the numbers by hundreds, tens and ones using blocks.
Write the expanded form for the last column.

Number	Draw	Expand
120		☐ + ☐ + ☐ = ☐
114		☐ + ☐ + ☐ = ☐
203		☐ + ☐ + ☐ = ☐
310		☐ + ☐ + ☐ = ☐
099		☐ + ☐ + ☐ = ☐